Adding and Subtraction

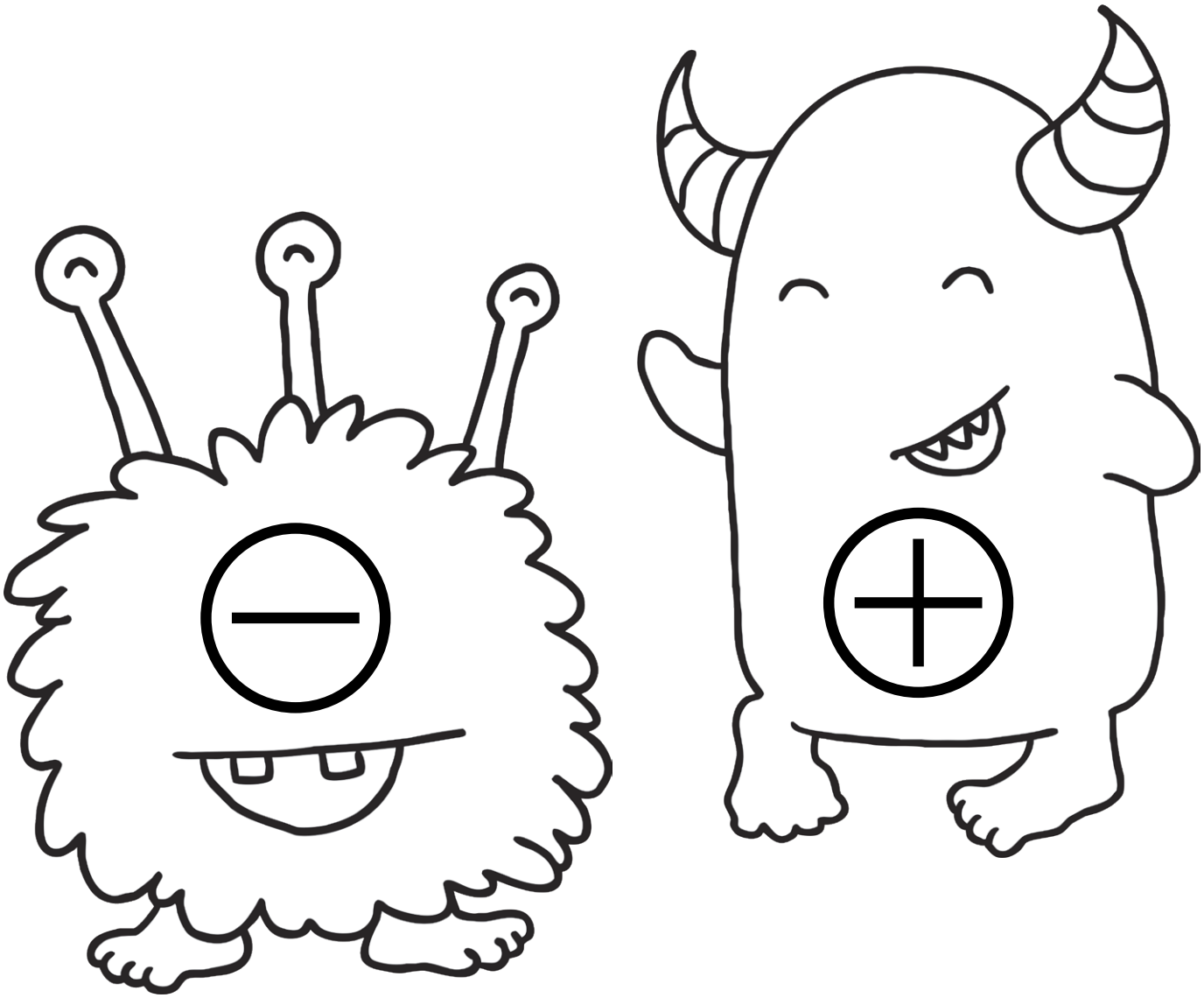

Adding Ones to a 3-Digit Number

Calculate the answers to the following:

1. 136 + 3 = _____
2. 212 + 4 = _____
3. 381 + 6 = _____
4. 494 + 5 = _____
5. 533 + 4 = _____
6. 620 + 7 = _____
7. 725 + 4 = _____
8. 952 + 7 = _____
9. 165 + 8 = _____
10. 224 + 7 = _____
11. 388 + 6 = _____
12. 478 + 5 = _____
13. 529 + 4 = _____
14. 645 + 9 = _____
15. 713 + 8 = _____
16. 995 + 6 = _____
17. 165 + 7 = _____
18. 252 + 6 = _____
19. 395 + 9 = _____
20. 478 + 1 = _____
21. 546 + 7 = _____
22. 659 + 3 = _____
23. 765 + 3 = _____
24. 971 + 8 = _____

Challenge

Explain how you would use 7 + 8 = 15 to calculate 537 + 8.

Subtracting Ones from a 3-Digit Number

Calculate the answers to the following:

1. 166 - 3 = _____
2. 295 - 4 = _____
3. 307 - 5 = _____
4. 489 - 7 = _____
5. 578 - 4 = _____
6. 636 - 2 = _____
7. 794 - 3 = _____
8. 959 - 8 = _____
9. 145 - 8 = _____
10. 213 - 7 = _____
11. 383 - 5 = _____
12. 491 - 4 = _____
13. 571 - 5 = _____
14. 678 - 9 = _____
15. 722 - 6 = _____
16. 982 - 4 = _____
17. 122 - 6 = _____
18. 279 - _____ = 271
19. _____ + = 329
20. 459 - 3 = _____
21. 566 + _____ = 557
22. 659 - 4 = _____
23. 779 - 5 = _____
24. _____ + 8 = 944

Challenge

Explain how you would use 14 - 8 = 6 to calculate 384 - 8.

Adding Tens to a 3-Digit Number

Calculate the answers to the following:

1. 153 + 30 = _____
2. 272 + 20 = _____
3. 301 + 60 = _____
4. 413 + 70 = _____
5. 523 + 40 = _____
6. 630 + 20 = _____
7. 737 + 50 = _____
8. 939 + 60 = _____
9. 142 + 80 = _____
10. 267 + 70 = _____
11. 398 + 60 = _____
12. 451 + 50 = _____
13. 564 + 80 = _____
14. 675 + 90 = _____
15. 761 + 70 = _____
16. 964 + 60 = _____
17. 102 + _____ = 172
18. 282 + 60 = _____
19. _____ + 30 = 424
20. 488 + 40 = _____
21. 537 + 90 = _____
22. _____ + 30 = 686
23. 770 + _____ = 850
24. 961 + 70 = _____

Challenge

Explain how you would use 7 + 8 = 15 to calculate 537 + 8.

Subtracting Tens from a 3-Digit Number

Calculate the answers to the following:

1. 178 - 30 = _____
2. 282 - 40 = _____
3. 377 - 50 = _____
4. 495 - 70 = _____
5. 581 - 40 = _____
6. 625 - 20 = _____
7. 767 - 50 = _____
8. 992 - 80 = _____
9. 131 - 80 = _____
10. 224 - 60 = _____
11. 357 - 90 = _____
12. 413 - 30 = _____
13. 537 - 50 = _____
14. 612 - 70 = _____
15. 727 - 60 = _____
16. 933 - 90 = _____
17. 134 - _____ = 74
18. 213 - 80 = _____
19. _____ - 70 = 276
20. 403 - 30 = _____
21. _____ - 90 = 486
22. 619 - 20 = _____
23. 717 - _____ = 647
24. 941 - 50 = _____

Challenge

Explain what other calculations you might use 13 - 8 = 5.

Adding Hundreds to a 3-Digit Number

Calculate the answers to the following:

1. 163 + 500 = _____
2. 345 + 600 = _____
3. 582 + 400 = _____
4. 273 + 300 = _____
5. 561 + 200 = _____
6. 170 + 700 = _____
7. 207 + 500 = _____
8. 719 + 100 = _____
9. 372 + 800 = _____
10. 460 + 700 = _____
11. 508 + 900 = _____
12. 721 + 500 = _____
13. 549 + 800 = _____
14. 672 + 700 = _____
15. 701 + 900 = _____
16. 927 + 600 = _____
17. 116 + 700 = _____
18. 352 + _____ = 1252
19. _____ + 400 = 859
20. 824 + 300 = _____
21. 562 + 900 = _____
22. _____ + 300 = 916
23. 752 + _____ = 1552
24. 911 + 700 = _____

Challenge

Explain how you would use 9 + 4 = 13 to calculate 931 + 400.

Subtracting Hundreds from a Three Digit Number

Calculate the answers to the following:

1. 353 - 200 = _____
2. 416 - 400 = _____
3. 531 - 300 = _____
4. 789 - 500 = _____
5. 564 - 300 = _____
6. 820 - 600 = _____
7. 707 - 500 = _____
8. 919 - 700 = _____
9. 268 - 200 = _____
10. 416 - 100 = _____
11. 547 - 300 = _____
12. 346 - 100 = _____
13. 564 - 400 = _____
14. 893 - 600 = _____
15. 507 - 500 = _____
16. 919 - 400 = _____

Challenge

Take any three digit number. You can subtract 100, 200, 300 or 400 once each, but you must not go below 0.

***e.g.* 672 - 100 = 572, 572 - 300 = 272, 272 - 200 = 72.**

100, 300 and 200 were subtracted to get to 72.

Can you always get to a number between or equal to 100 and 1?

If you use as many sutractions as possible are there any patterns?

Adding 3-Digit and 2-Digit Numbers - No Carrying

Calculate the answers to the following:

534	213	304	672
+ 45	+ 62	+ 84	+ 16
_____	_____	_____	_____
130	802	529	281
+ 56	+ 92	+ 50	+ 17
_____	_____	_____	_____
552	607	628	327
+ 36	+ 72	+ 21	+ 51
_____	_____	_____	_____
474	153	371	
+ 15	+ 44	+ 22	
_____	_____	_____	

Calculate the following calculations:

4 _ 2	_ 5 3	8 _ 8
+ 15	+ 4 _	+ 21
467	796	84 _

Adding 3-Digit and 2-Digit Numbers - With Carrying

Calculate the answers to the following:

673	457	304	615
+ 18	+ 25	+ 69	+ 38
_____	_____	_____	_____
149	805	672	581
+ 16	+ 85	+ 42	+ 67
_____	_____	_____	_____
292	670	662	387
+ 36	+ 72	+ 75	+ 51
_____	_____	_____	_____
476	158	379	
+ 45	+ 74	+ 26	
_____	_____	_____	

Calculate the following calculations:

3 __ 2	__ 4 7	8 __ 8
+ 5 5	+ 4 __	+ 6 5
4 3 7	7 9 6	__ 4 __

Subtracting 2-Digit Numbers from 3-Digit Numbers
No Exchanging

Calculate the answers to the following:

4 7 9	3 3 7	5 8 4	4 7 8
- 1 8	- 2 5	- 6 1	- 3 8
_____	_____	_____	_____
7 4 8	5 6 3	6 5 2	5 6 9
- 1 6	+ 1 2	- 3 2	- 6 7
_____	_____	_____	_____
2 9 8	6 7 7	6 9 7	3 8 7
- 3 6	- 7 2	- 7 5	- 5 1
_____	_____	_____	_____

Calculate the following calculations:

3 __ 7	5 4 __	8 __ 8
- 5 __	- __ 2	- 6 __
3 0 2	5 1 5	8 3 3

Subtracting 2-Digit Numbers from 3-Digit Numbers With Exchanging

Calculate the answers to the following:

3 4 3	6 4 1	4 7 2	4 7 3
- 1 8	- 2 5	- 6 7	- 3 8
_____	_____	_____	_____
6 2 0	3 6 4	4 1 5	5 2 8
- 1 6	+ 4 6	- 3 3	- 6 7
_____	_____	_____	_____
1 2 6	6 7 3	6 0 7	9 1 6
- 3 1	- 8 2	- 6 4	- 5 3
_____	_____	_____	_____

Calculate the following calculations:

2 __ 2	4 7 __	8 __ 1
- 3 __	- __ 4	- 6 __
2 2 0	4 4 9	__ 2 4

Adding Two 3-Digit Numbers - No Carrying

Calculate the answers to the following:

273	451	304	615
+ 514	+ 225	+ 463	+ 172
_____	_____	_____	_____
153	805	572	531
+ 716	+ 102	+ 213	+ 267
_____	_____	_____	_____
202	370	622	312
+ 236	+ 116	+ 375	+ 251
_____	_____	_____	_____
476	155	371	
+ 403	+ 234	+ 628	
_____	_____	_____	

Calculate the following calculations:

4 __ 2	941	7 __ 5
+ 3 __	+ 4 __	+ 22
437	9 __ 6	74 __

Adding Two 3-Digit Numbers - With Carrying

Calculate the answers to the following:

323 + 518 _____	607 + 228 _____	507 + 463 _____	319 + 142 _____
257 + 706 _____	505 + 109 _____	672 + 243 _____	591 + 367 _____
572 + 336 _____	760 + 615 _____	822 + 345 _____	912 + 461 _____
476 + 485 _____	655 + 738 _____	379 + 648 _____	

Calculate the following calculations:

5 _ 8 + 3 _ 1487	641 + _ 7 _ 12 _ 4	4 _ 5 + 878 1 _ 5 _

Subtracting Two 3-Digit Numbers - No Exchanging

Calculate the answers to the following:

569	346	774	652
- 315	- 125	- 453	- 420
_____	_____	_____	_____
628	573	832	599
- 305	+ 512	- 232	- 467
_____	_____	_____	_____
298	687	988	768
- 136	- 471	- 575	- 251
_____	_____	_____	_____
555	596	368	
- 345	- 374	- 220	
_____	_____	_____	

Calculate the following calculations:

34_	_48	7_4
- 2_4	- 30_	- _60
_33	2_6	43_

Subtracting Two 3-Digit Numbers - With Exchanging

Calculate the answers to the following:

451	840	472	481
- 218	- 525	- 238	- 323
_____	_____	_____	_____
690	726	427	519
- 526	+ 419	- 233	- 450
_____	_____	_____	_____
353	627	622	951
- 136	- 471	- 394	- 652
_____	_____	_____	_____

Calculate the following calculations:

73 _	_ 70	_ 01
- 4 _ 7	- 29 _	- 4 _ 8
_ _ 81	1 _ 6	33 _

Checking 2 by 2-Digit Mixed Calculations - With Carrying and Exchanging

Calculate the answer to the following calculations and check by using the inverse (addition or subtraction). Choose the best method for you - column method, number line, near doubles etc.

76 + 45 =	**97 - 38 =**
72 - 48 =	**64 + 38 =**
82 - 65 =	**49 + 46 =**
93 + 59 =	**68 - 29 =**

Challenge

Explain how you might check your answer to this calculation: **47 + 54 + 35 =**

Checking 3 by 2-Digit Mixed Calculations - With Carrying and Exchanging

Calculate the answer to the following calculations and check by using the inverse (addition or subtraction). Choose the best method for you - column method, number line, near doubles etc.

419 + 79 =	**608 - 57 =**
437 - 49 =	**372 + 88 =**
673 - 46 =	**514 + 49 =**
586 + 97 =	**970 - 74 =**

Challenge

Use 2 different methods to calculate and check this calculation. **365 - 87 =**
Can you explain which method you find better?

Checking 3 by 3-Digit Mixed Calculations - With Carrying and Exchanging

Calculate the answer to the following calculations and check by using the inverse (addition or subtraction). Choose the best method for you - column method, number line, near doubles etc.

245 + 356 =	**562 - 347 =**
703 - 459 =	**509 + 389 =**
825 - 286 =	**672 + 319 =**
592 + 209 =	**913 - 387 =**

Challenge

Explain how you might use the inverse to check this calculation. **541 + 518 + 265 =**

Checking 3 by 3-Digit Mixed Calculations - With Carrying and Exchanging

Calculate the answer to the following calculations and check by using the inverse (addition or subtraction). Choose the best method for you - column method, number line, near doubles etc.

34 23 57	16 59 75	92 45 137
_____ + _____ = ____ _____ + _____ = ____ _____ - _____ = ____ _____ - _____ = ____	_____ + _____ = ____ _____ + _____ = ____ _____ - _____ = ____ _____ - _____ = ____	_____ + _____ = ____ _____ + _____ = ____ _____ - _____ = ____ _____ - _____ = ____
87 240 153	**393 240 153**	**616 240 153**
_____ + _____ = ____ _____ + _____ = ____ _____ - _____ = ____ _____ - _____ = ____	_____ + _____ = ____ _____ + _____ = ____ _____ - _____ = ____ _____ - _____ = ____	_____ + _____ = ____ _____ + _____ = ____ _____ - _____ = ____ _____ - _____ = ____

Create two addition and two subtraction calculations from each set of three numbers, writing the full calculations in the given box.

26 97 123	86 134 48	364 213 151
652 589 63	**572 801 229**	**371 912 1283**

Estimated Answers

To answer the following questions decide which multiple of 10 each number is closest to and then add or subtract the numbers. Trying to answer quickly will help you to practise estimating rather than working the answer out.

Example

1. 32 + 59 =

My estimate: 30 + 60 = 90

Estimating Addition:

1. 32 + 59 =

My estimate: ☐ + ☐ =

2. 23 + 28 =

My estimate: ☐ + ☐ =

3. 51 + 53 =

My estimate: ☐ + ☐ =

4. 81 + 33 =

My estimate: ☐ + ☐ =

5. 89 + 27 =

My estimate: ☐ + ☐ =

6. 59 + 92 =

My estimate: ☐ + ☐ =

7. 132 + 19 =

My estimate: ☐ + ☐ =

8. 88 + 109 =

My estimate: ☐ + ☐ =

9. 127 + 152 =

My estimate: ☐ + ☐ =

10. 353 + 281 =

My estimate: ☐ + ☐ =

Estimating Subtraction:

1. 58 - 32 =

My estimate: ☐ - ☐ =

2. 79 - 22 =

My estimate: ☐ - ☐

3. 104 - 51 =

My estimate: ☐ - ☐ =

4. 121 - 33 =

My estimate: ☐ - ☐ =

5. 129 - 27 =

My estimate: ☐ - ☐ =

6. 229 - 92 =

My estimate: ☐ - ☐ =

7. 132 - 17 =

My estimate: ☐ - ☐ =

8. 288 - 109 =

My estimate: ☐ - ☐ =

9. 257 - 152 =

My estimate: ☐ - ☐ =

10. 353 - 281 =

My estimate: ☐ - ☐ =

Exemplary Calculation Procedure

Estimating, Answering and Checking with Inverse Operation

1. Begin by estimating your answer using the nearest multiple of 10 for each number.
2. Perform the exact calculation using your chosen method.
3. Check that your answer is close to your estimate.
4. Check your answer is correct by working backwards using the inverse operation.

Addition Calculations:

Example:

Number Sentence	My Estimate	Calculation	Answer close to estimate	Check with Inverse	Correct?
e.g. 57 + 39	60 + 40 = 100	$\begin{array}{r} 5\ 7 \\ +\ 3\ 9 \\ \hline 9\ 6 \end{array}$	96/100 = Yes!	$\begin{array}{r} 8\ \cancel{9}^{1}\ 6 \\ -\ 3\ 9 \\ \hline 5\ 7 \end{array}$	Yes!

Number Sentence	My Estimate	Calculation	Answer close to estimate	Check with Inverse	Correct?
1. 39 + 23					
2. 18 + 54					
3. 67 + 54					
4. 126 + 43					

5. 218 + 133					

Subtraction Calculations:

Example:

Number Sentence	My Estimate	Calculation	Answer close to estimate	Check with Inverse	Correct?
e.g. 84 - 29	80 – 30 = 50	7 ~~8~~ 4 - 2 9 5 5	50/55 = Yes!	5 5 + 2 9 8 4 1	Yes!

Number Sentence	My Estimate	Calculation	Answer close to estimate	Check with Inverse	Correct?
1. 59 - 22					
2. 97 - 18					
3. 126 - 32					
4. 188 - 52					
5. 352 - 169					

Addition and Subtraction Word Problems

Solve the following problems:

1. There are 167 books in one classroom and 392 books in the other.
   How many books are there altogether in both classrooms?
2. Jay has a collection of 263 football cards. His brother has 189.
   How many more football cards does Jay have?
3. A family drive 208 miles from London to Manchester and then 213 miles to Glasgow.
   How far did they travel altogether?
4. A cricket team score 456 in the first innings and 249 in the second innings.
   How many runs did they score altogether?
5. Jenny has £6.67. She spends £2.85 on a present for her brother.
   How much money does she have altogether.
6. Abi collects stamps. She has 351 in a box and 456 in a book.
   How many does she have altogether?
7. A lorry driver has a 561 mile journey. He stops for a break after 314 miles.
   How much further has he to travel?
8. A pack of Christmas cards costs £5.49.
   How much change would there be from £10.00?
9. A packet of lentils weighs 450g and a packet of kidney beans weighs 385g.
   How much do they both weigh altogether?
10. A shopkeeper has 367 bottles of lemonade.
    He orders 480 more. How many bottles of lemonade will he have now?

Challenge

Two children have 720 marbles between them.
Jay has 126 more than Abi.
How many does Abi have?

Addition and Subtraction Using Worded Calculations

Solve the following problems:

1. What number is five more than two hundred and fifty nine?
2. What number is 451 subtract 246?
3. How much larger is 817 than 662?
4. What number is three hundred and six more than four hundred and nineteen?
5. What number is the difference between two hundred and sixteen and three hundred and nine?
6. Add five hundred and ninety three and three hundred and sixty eight.
7. What number is four hundred and sixty five less than seven hundred and twelve?
8. Increase £5.73 by £6.45.
9. What number is the sum of six hundred and forty and five hundred and seventy six?
10. Decrease 790 by 213.
11. Add together £2.58, £6.27 and £7.03
12. What number is two hundred and fourteen minus one hundred and seventeen?
13. Take £271 away from £604
14. If I increase a number by 382 and get 901, what number did I start with?
15. Add together 219 and 734, then subtract 486.

Challenge

Use the digits 1 to 9 to make three numbers that add up to 900.

Adding Two 2-Digit Numbers Beyond 100 Worksheet 1

Add together these two digit numbers:

1) 61 + 72 = ____	2) 95 + 64 = ____	3) 75 + 78 = ____	4) 47 + 83 = ____	5) 29 + 86 = ____	6) 74 + 93 = ____	7) 56 + 87 = ____
8) 79 + 45 = ____	9) 38 + 88 = ____	10) 66 + 57 = ____	11) 87 + 56 = ____	12) 92 + 93 = ____	13) 62 + 79 = ____	14) 74 + 76 = ____
15) 83 + 74 = ____	16) 70 + 65 = ____	17) 38 + 72 = ____	18) 93 + 87 = ____	19) 65 + 93 = ____	20) 88 + 86 = ____	21) 67 + 74 = ____

REGENT STUDIES
Focused education on life's walk!
www.regentstudies.com

Adding Two 2-Digit Numbers Beyond 100 Worksheet 2

Add together these two digit numbers:

1) 45
+85
___

2) 63
+73
___

3) 33
+72
___

4) 32
+69
___

5) 49
+92
___

6) 57
+65
___

7) 83
+89
___

8) 72
+70
___

9) 18
+87
___

10) 77
+66
___

11) 69
+78
___

12) 71
+92
___

13) 39
+86
___

14) 79
+69
___

15) 58
+78
___

16) 93
+96
___

17) 85
+82
___

18) 56
+99
___

19) 78
+71
___

20) 68
+56
___

21) 83
+76
___

REGENT STUDIES
Focused education on life's walk!
www.regentstudies.com

Adding Two 2-Digit Numbers Beyond 100 Worksheet 3

Add together these two digit numbers:

1) 57 +64 ____	2) 38 +97 ____	3) 26 +87 ____	4) 56 +54 ____	5) 98 +56 ____	6) 72 +87 ____	7) 82 +54 ____
8) 92 +61 ____	9) 78 +79 ____	10) 51 +76 ____	11) 94 +64 ____	12) 73 +96 ____	13) 26 +76 ____	14) 84 +79 ____
15) 52 +69 ____	16) 73 +93 ____	17) 46 +72 ____	18) 91 +67 ____	19) 77 +27 ____	20) 22 +95 ____	21) 64 +47 ____

REGENT STUDIES
Focused education on life's walk!
www.regentstudies.com

Subtracting Tens and Ones from 3-Digit Numbers, Not Crossing 100

1) 100
- 40

2) 108
- 64

3) 112
60

4) 116
- 82

5) 130
- 56

6) 101
- 70

7) 170
- 71

8) 165
- 80

9) 128
- 70

10) 149
- 70

11) 130
68

12) 102
- 80

13) 125
- 90

14) 130
- 69

15) 138
- 70

16) 105
- 70

17) 109
- 50

18) 140
- 99

19) 132
- 30

20) 119
- 54

21) 154
- 30

Subtracting Tens and Ones from 3-Digit Numbers, Crossing 100

1) 153
- 84

2) 185
- 83

3) 167
- 56

4) 184
- 32

5) 149
- 37

6) 148
- 84

7) 134
- 63

8) 187
- 99

9) 190
- 76

10) 198
- 23

11) 175
- 99

12) 138
- 62

13) 170
- 90

14) 174
- 75

15) 154
- 36

16) 186
- 84

17) 191
- 36

18) 145
- 64

19) 131
- 57

20) 128
- 57

21) 198
- 32

REGENT STUDIES
Focused education on life's walk!
www.regentstudies.com